Near Gogate Jogalekar College, Ratnagiri.

Time : 2 Hours **Preliminary Paper - 2 (2022-23)** **Total Marks : 40**

Note : 1. All questions are compulsory.
2. Questions/Activities 1 to 5 are based on History and Questions/Activities 6 to 9 are based on Political Science.
3. It is Compulsory to write a complete statement as answer in Question No. 1 (A) and Question No. 6.
4. In Question No. 2 (A) and 8 (B) the appropriate answer is expected to be written by pen only in the concept map.
5. The numbers to the right of the questions indicate full marks.
6. Answer should be written in blue or black ink.

Q. 1. (A) Complete the sentences by choosing the correct options : **3**

1) Bhilar is known as the 'Village of .....' .
a) mangoes b) forts c) books d) plants

2) The arts of painting and sculpting are ..... .
a) visual arts b) performing arts c) folk arts d) classical arts

3) …… are supposed to be the first *keertankar* in Maharashtra.
a) Saint Tukaram b) Saint Namdev c) Saint Dnyanehshwar d) Saint Eknath

Q. 1. (B) Identify and write the wrong pair in the following sets : **3**

1) i. Humayun's tomb – Delhi
ii. Mahabodhi temple complex – Bodh Gaya
iii. Sun temple – Khajuraho
iv. Nalanda – University Bihar

2) i. Kesari – daily
ii. Pragati - weekly
iii. Digdarshan - monthly magazine
iv. Bharatiya Itihas ani Samskruti – chronicle : no fixed time.

3) i) *Raigadala Jevha Jag Yete* – Vasant Kanetkar
ii) *Tilak Ani Agarkar* – Vishram Bedekar
iii) *Sashtang Namaskar* – Acharya Atre
iv) *Ekach Pyala* – Annasaheb Kirloskar

Q. 2. (A) Do as directed : (Any TWO) **4**

1)

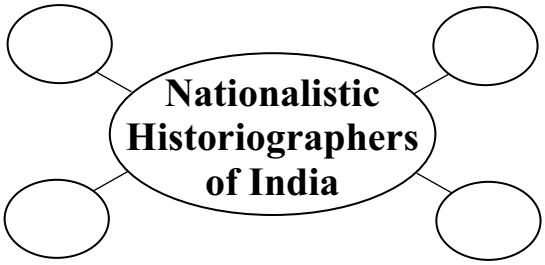

Complete the concept map :

2)

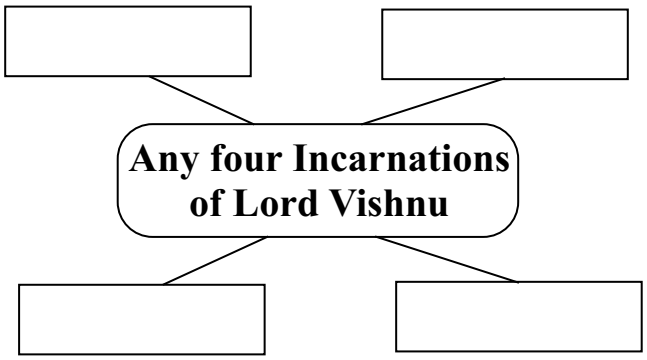

Complete the concept map :

3)

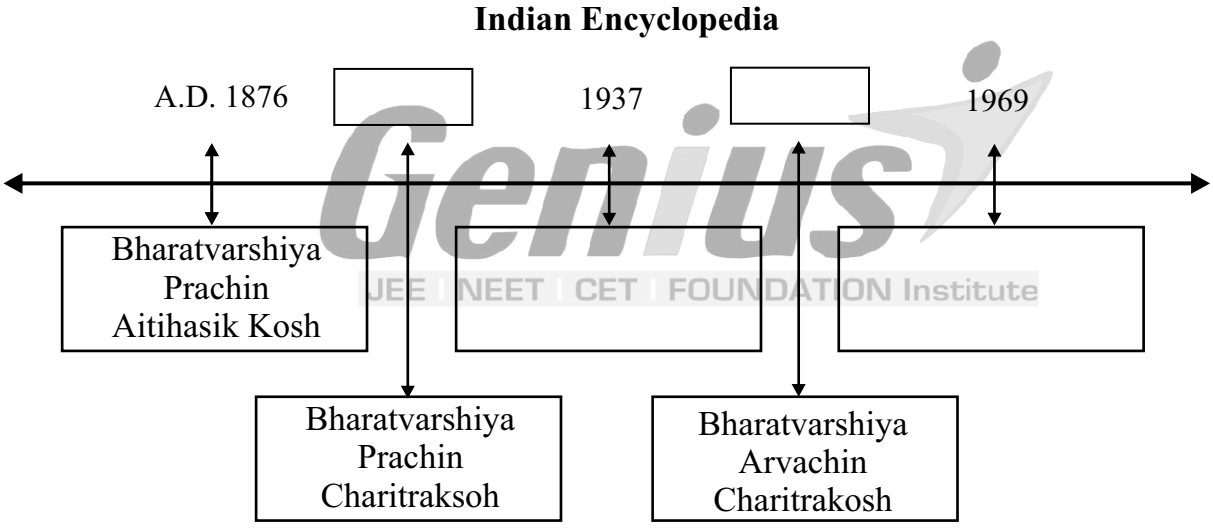

Complete the concept map :

Genius JEE | NEET | CET | FOUNDATION Institute

Q. 2. (B) Write short notes : (Any TWO) **4**

1) Annales School
2) Television
3) Marco Polo

Q. 3. Explain the following statements with reasons : (Any TWO) **4**

1) Rajtarangini is quite close to the concept of modern historiography.
2) It is necessary to preserve the tradition like *Chitrakathi*, which is on the verge of extinction.
3) Any information received through mass media needs to be reviewed critically.
4) Toys and traditions tell about cultural history of a place.

Q. 4. Read the given passage and answer the questions given below : **4**

The earliest museum (6th century B.C.E.) in the world was discovered during the excavations at the city of 'Ur' in Mesopotamia. The excavations were conducted by Sir Leonard Woolley (1922-1934). This museum was built by the princess of Mesopotamia. Her name was Ennigaldi. She herself was the curator of the museum.

A noteworthy feature of the that museum is the clay tablets inscribed with the descriptions of exhibited artefacts.

Questions :

1) Were was the earliest museum discovered in the world ? 1
2) Who built this museum? 1
3) Explain the noteworthy feature of the museum at 'Ur'. 2

Q. 5. Answer the following questions in detail : (Any TWO) 6

1) Explain Leopold von Ranké's perspective of history ?
2)

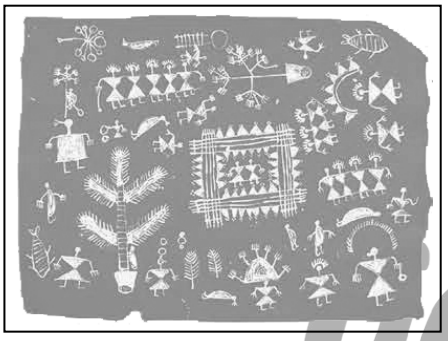

Observe the illustration of Warli Painting and write about it :

Questions :

a) Name of the painting tradition
b) Nature's description of nature.
c) State Designing features.

3) Explain the close tie between sports and history.
4) Which tasks are important in archives' management.

genius
CET | FOUNDATION Institute

Political Science

Q. 6. Complete the sentences by choosing the correct option : 2

1) ..... ensures transparency and accountability of government.
a) Right to Information Act b) Dowry Prohibition Act
c) Food Security Act d) POCSO Act

2) The major challenges faced by all democratic nations in the world is .....
a) naxal activities b) religious conflicts
c) importance of muscle power d) deepening the roots of democracy.

Q. 7. Explain whether the following statements are TRUE or FALSE with reasons : (Any TWO) 4

1) Indian democracy is considered the largest democracy in the world.
2) Political parties act as a link between government and people.

3) Importance of the problems of farmers and tribals has increased in the left extremist movement.

Q. 8. (A) Explain the concept : (Any ONE) **2**

1) Reorganising the constituencies
2) Tribal movement

Q. 8. (B) Do as directed : (Any ONE) **2**

1) Complete the following table :

Sr.No.	Year	Event
1.	1950	.....
2.	.....	73rd and 74th amendment to Indian Constitution
3.	2005	.....
4.	.....	Maximum number of women MPs

2)

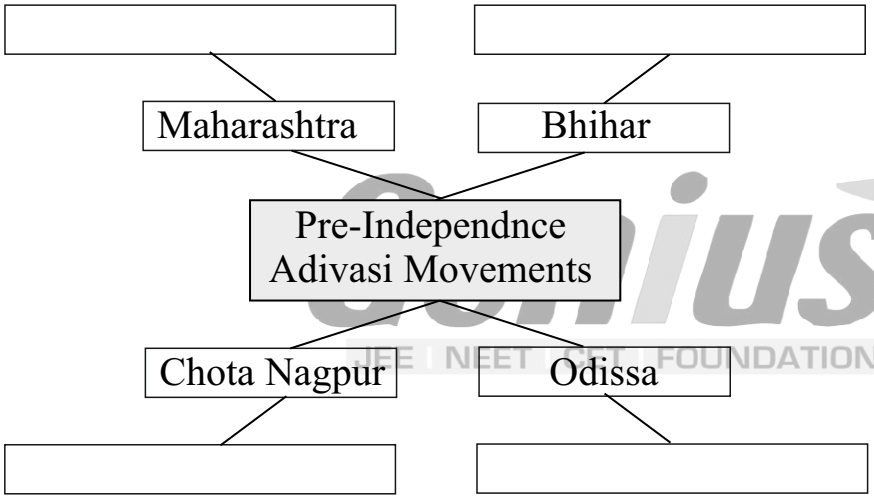

Complete the following concept map :

Genius JEE | NEET | CET | FOUNDATION Institute

Q. 9. Answer in brief : (Any ONE) **2**

1) Explain the functions of the Election Commission.
2) What changes have taken place in the nature of political parties in India?